**Subtract by Taking Away (9.B.1)**

Date: _____

1. How many apples are left in each group when you take 1 away?
   Draw the correct amount and write the number on the line.

| | | | | | |
|---|---|---|---|---|---|
| | take away | | makes | | _____ |
| | take away | | makes | | _____ |
| | take away | | makes | | _____ |
| | take away | | makes | | _____ |
| | take away | | makes | | _____ |

2. Write the missing numbers.

(a)

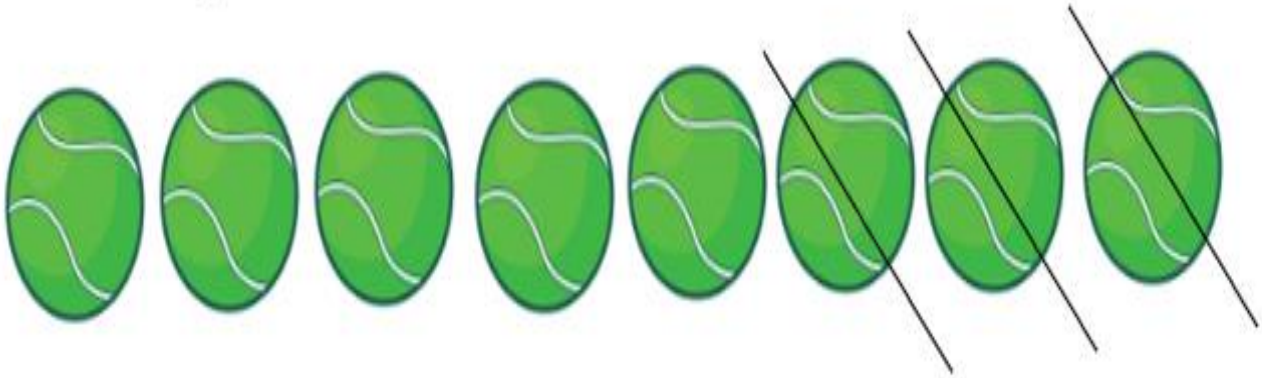

8 − 3 = _____

(b) 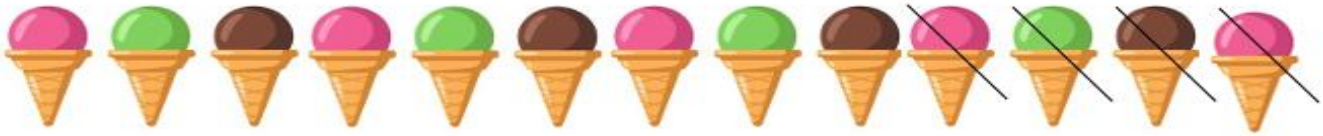

13 – _____ = _____

(c) 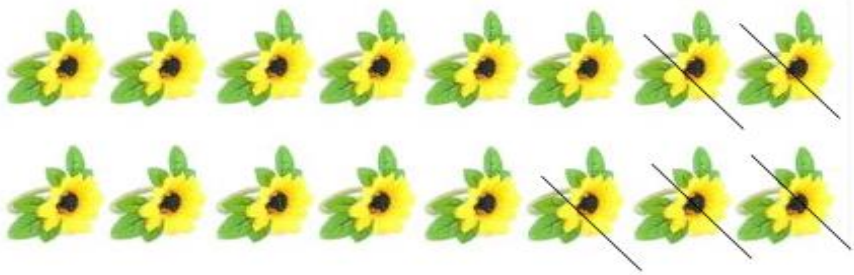

_____ – 5 = _____

3. There are 12 oranges on the table.
   David puts 3 oranges on a plate.
   How many oranges are left on the table?

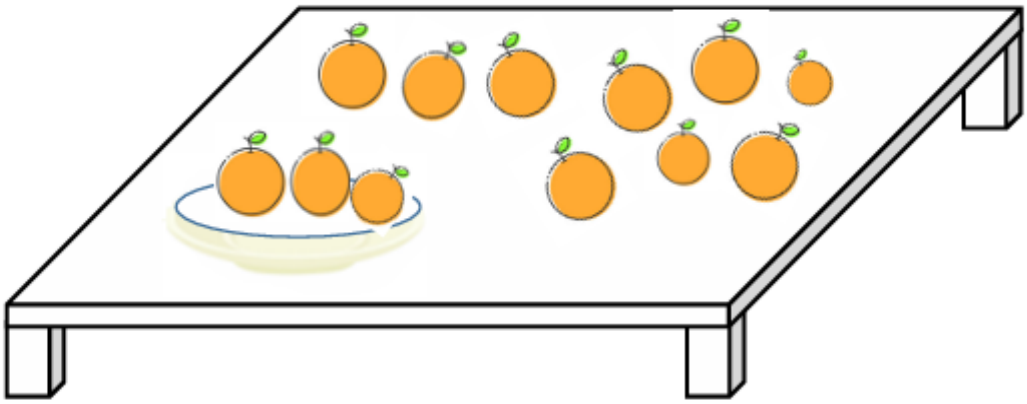

_____oranges

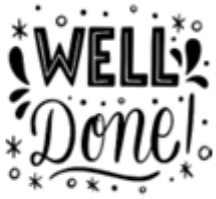