Describe and Compare Lengths (11.A.1)

Date: _____

1. Fill in the blanks.

pencil	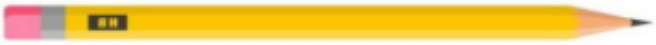
key	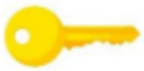
eraser	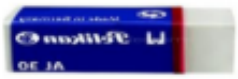
glue stick	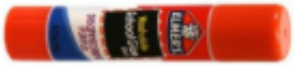

(a) The _____ is the longest.

(b) The _____ is the shortest.

(c) The _____ is longer than the key.

(d) The _____ is shorter than the glue stick.

2.

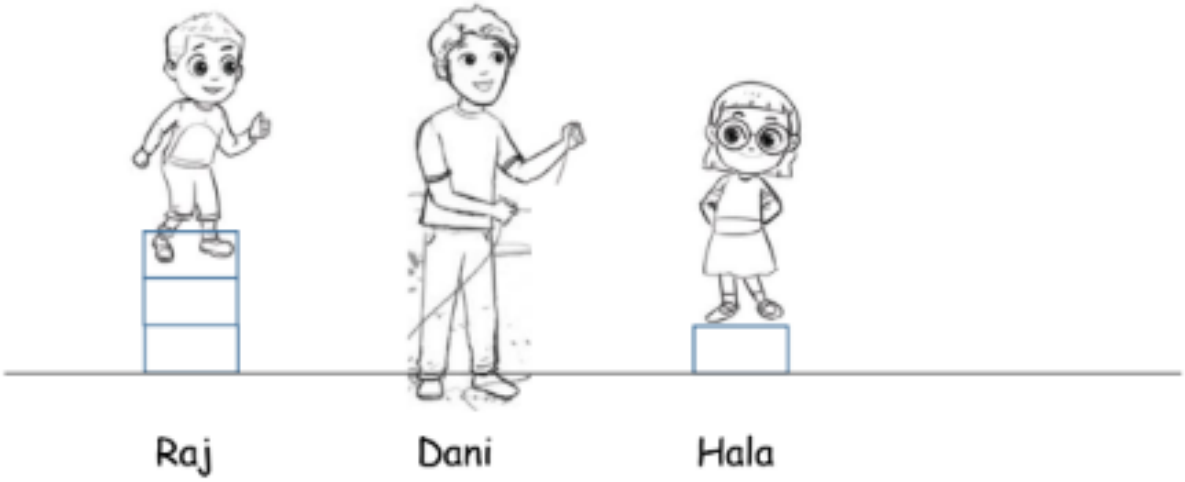

Look at the picture then answer the questions.

(a) Who is the tallest? _____

(b) Can we tell who is the shortest? Why?

_____

_____

3.

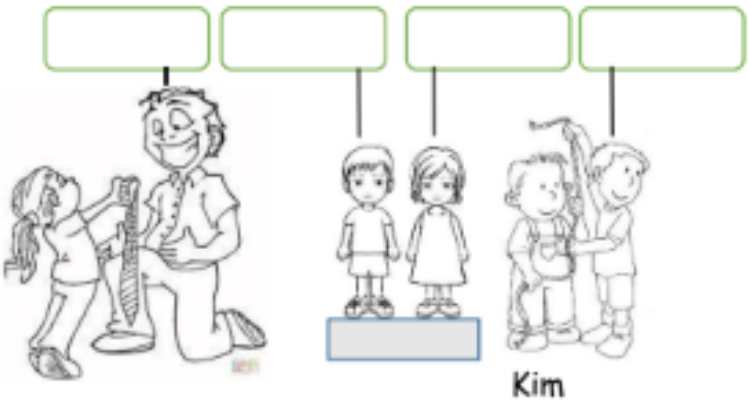

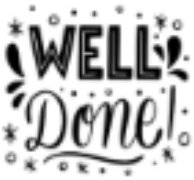

Read the following and name the people in the picture.

(a) Carl is the tallest.

(b) Ali is the shortest.

(c) Peter is shorter than Carl but taller than Kim.

(d) Rona is as tall as Ali.