Worksheet A

Describe and Compare Lengths

Level 1 Level 2 Level 3

If you are not sure, you can refer to Student's Book pages 130 to 133.

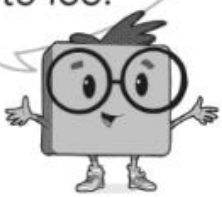

1 Tick (✔) the taller object.

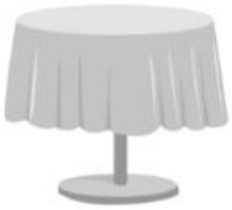

☑

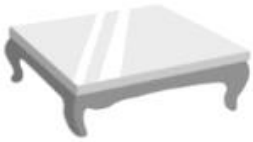

☐

2 Tick (✔) the longer object.

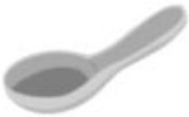

☐

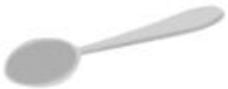

☑

3 Tick (✔) the shorter object.

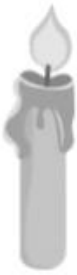

☐

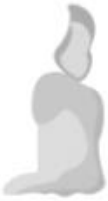

☑

Activity Book p.88

4 **a** Draw a ring around the tallest animal.

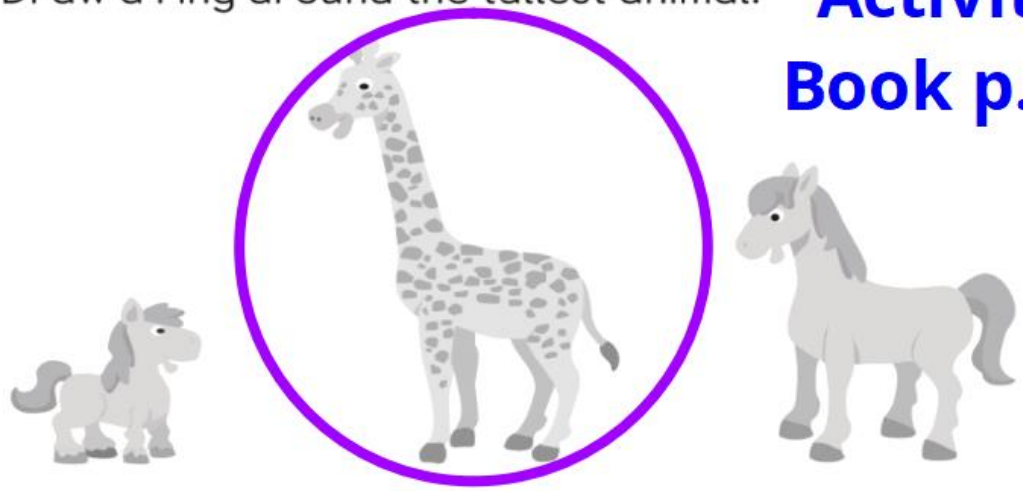

b Draw a ring around the longest pencil.

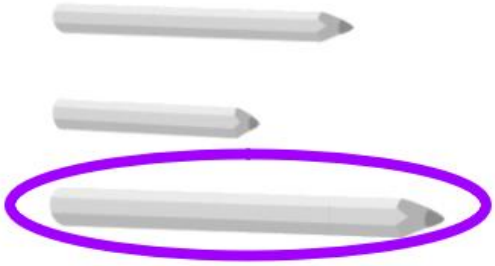

c Draw a ring around the shortest building.

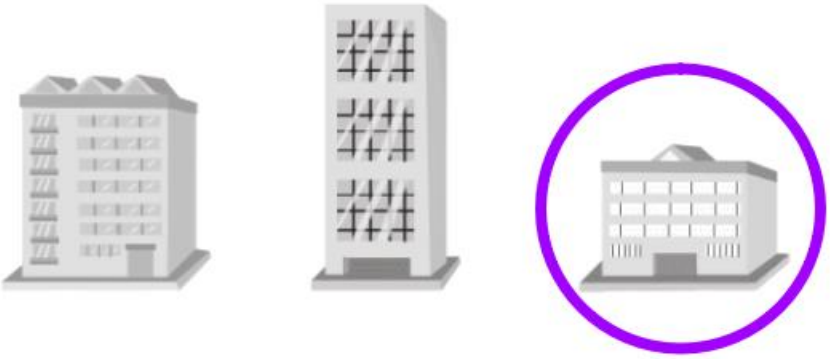

d Draw a ring around the longest string of beads.

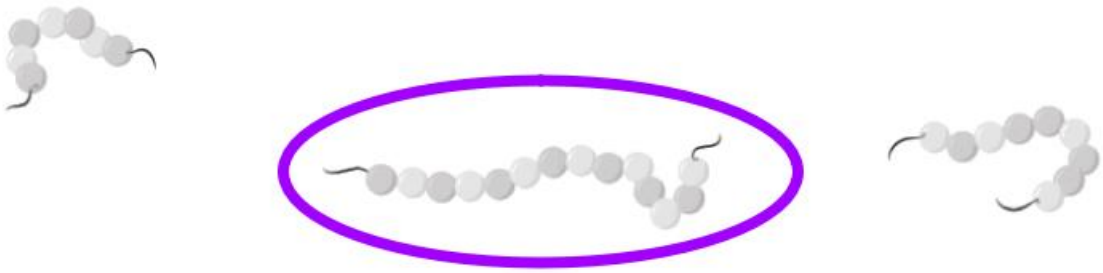

5

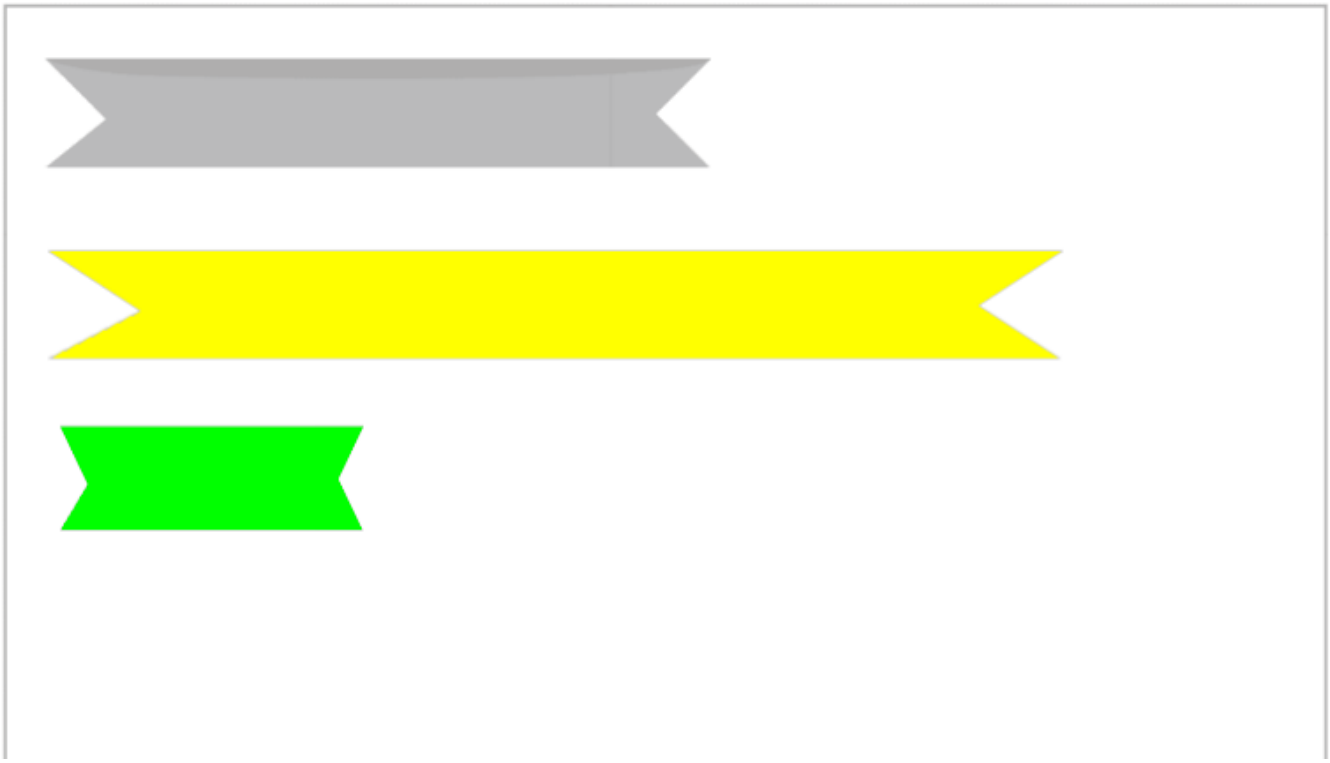

Draw two more ribbons.

Colour the longest ribbon yellow.

Colour the shortest ribbon green.