Count, Read and Write Numbers to 100 (I.A.I)

Objectives

Read and write numbers up to 100 in numerals and in words.

Date: _____

1.

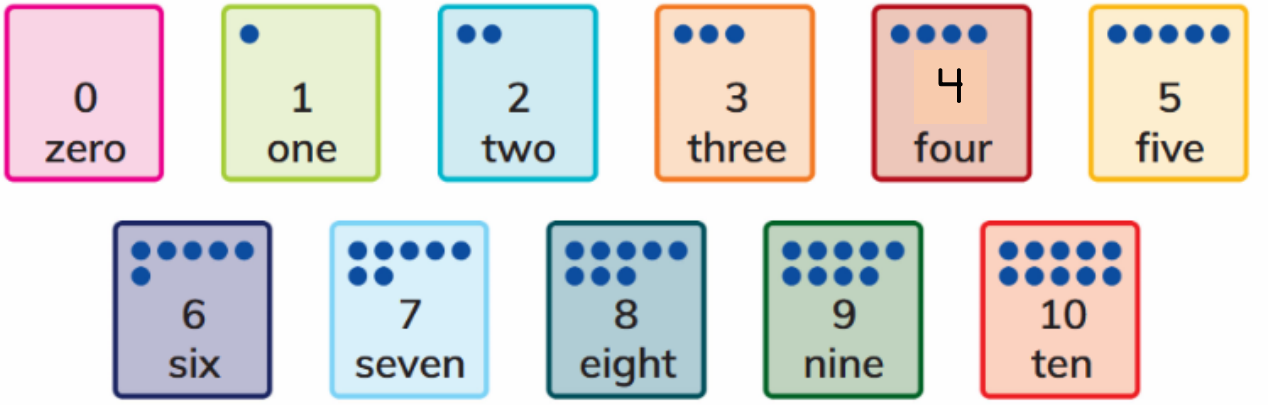

Count the spots and read the number word.

2.

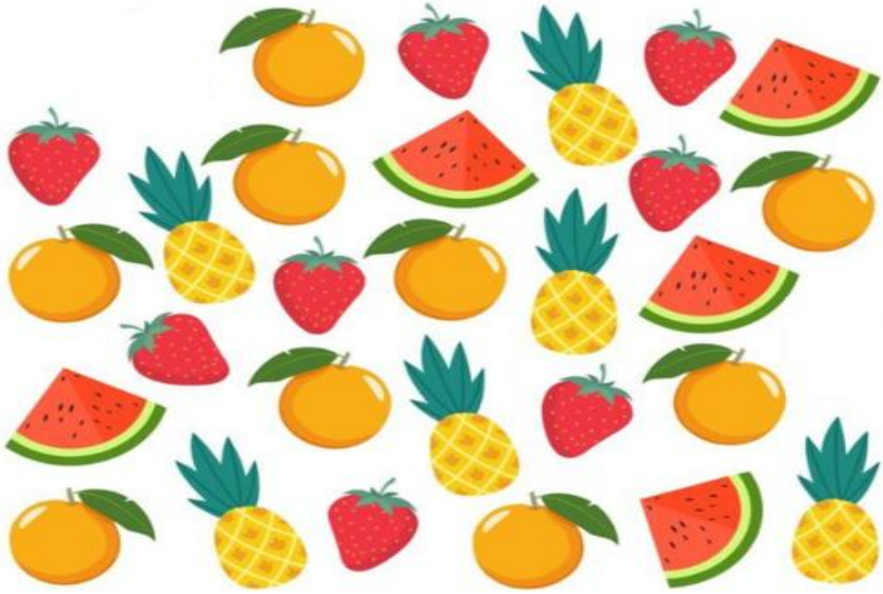

Count and write the number in words and in numeral for each fruit.

	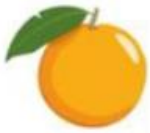	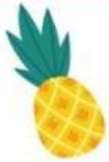	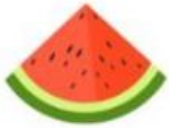	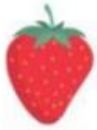
In numeral				
In words	_____	_____	_____	_____

3. Write the missing word or number on the ten frame.
The first one has been done for you.

1 one	2 _____	☐ three	4 _____	☐ five
6 _____	7 _____	☐ eight	9 _____	10 _____

4.

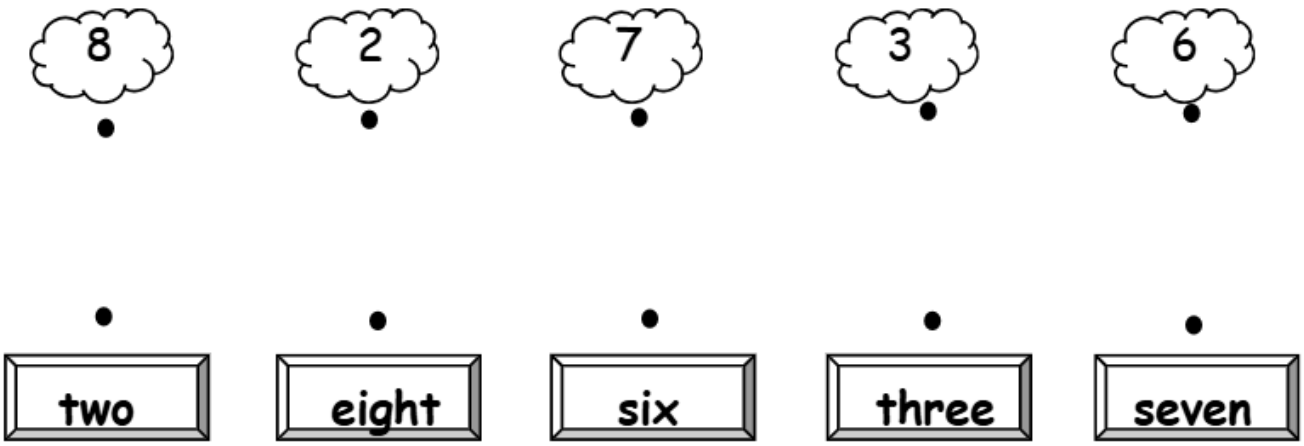

Match.

5. Draw a basket with zero fruit in it.

6. Write **(yes)** if the two boxes have the same number of objects.
Write **(no)** if they have different number of objects.

A	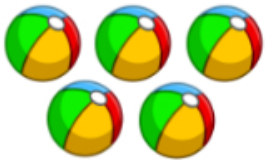	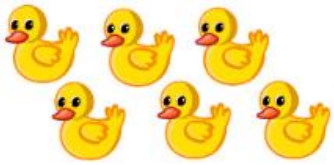	_____
B	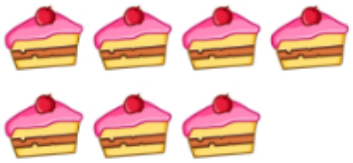	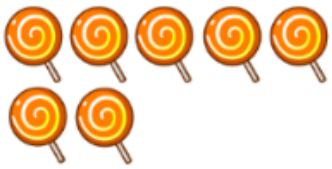	_____

7. How many kids can you see? Write the number in the box.

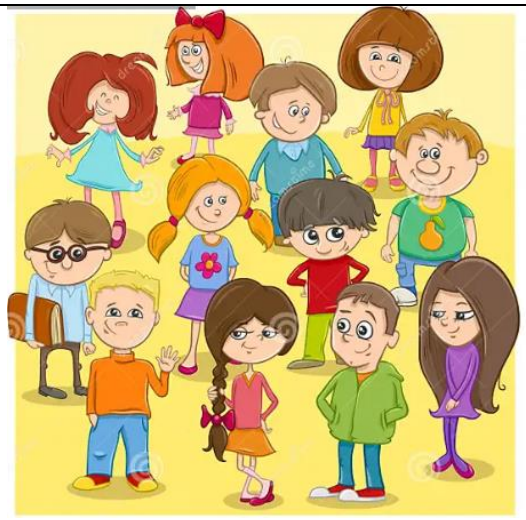	_____

8. Count the objects. Complete the table.

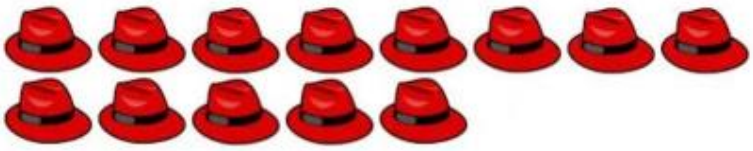	13	_____
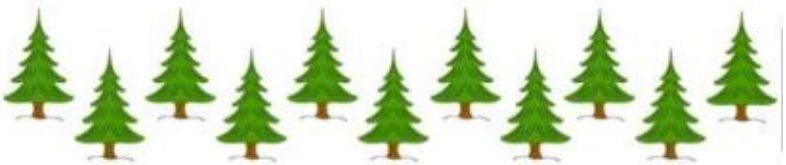	___	eleven

9. Match.

fourteen	eighteen	sixteen	nineteen	seventeen

18	19	17	14	16

10. Write the **number word** or **figure/numeral**.

	12	twenty		fourteen	
	10	sixteen			2

11.

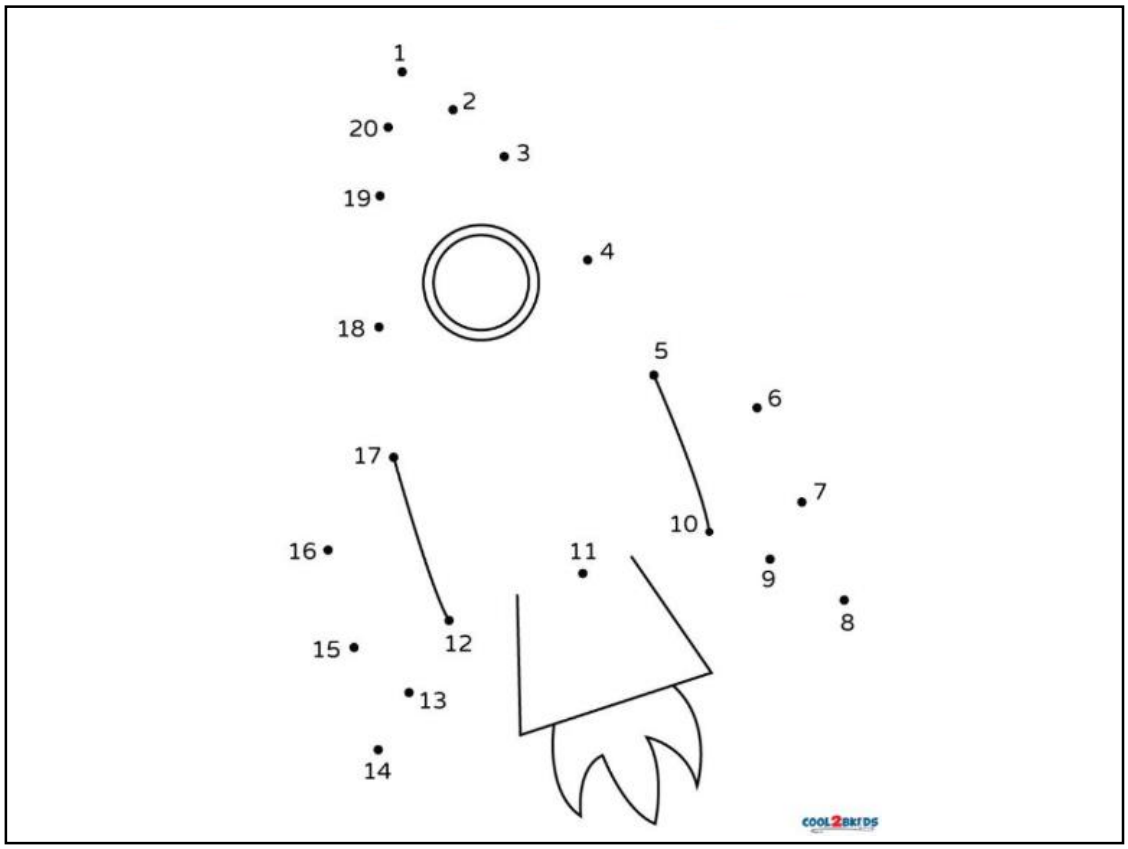

Connect the dots from 1 to 20. Colour the pictures

12.

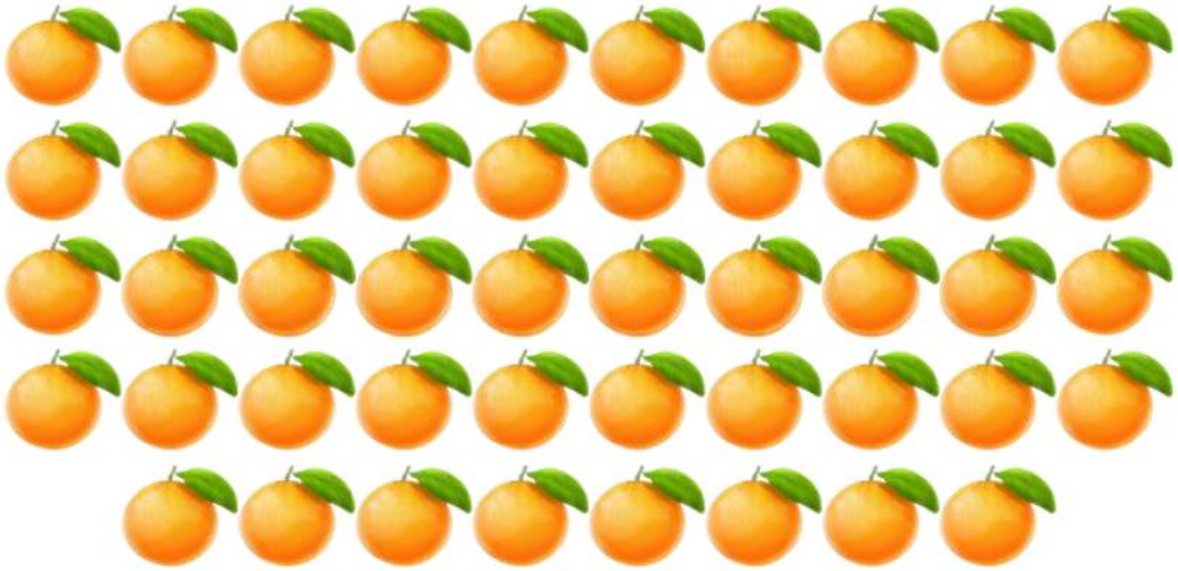

How many oranges are there altogether?

in numerals: _____ in words: _____

13. Match the numbers to the number words.

thirty-seven	73
ninety-one	91
fourteen	37
seventy-three	40
forty	14

14. How many are there?

	in numerals	in words
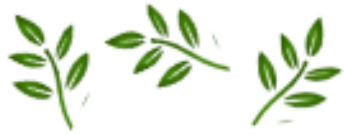 leaves	_____	_____
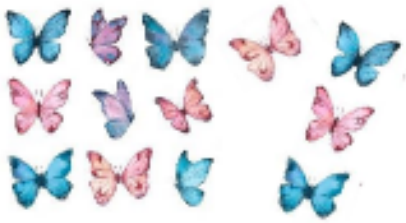 butterflies	_____	_____
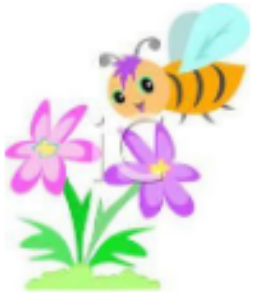 flowers	_____	_____
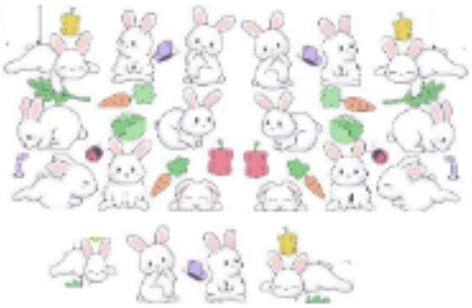 rabbits	_____	_____
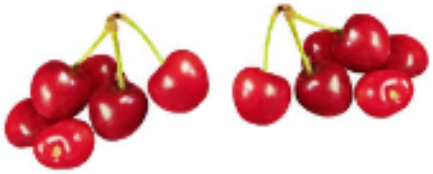 cherries	_____	_____

15. Circle the correct number words.

a) 32 is: thirty twenty-three thirty-two

b) 13 is: thirteen thirty thirty-one

16. Write all the numbers that are **between** each pair of numbers.

36 and 42 _____

79 and 86 _____

17. Fill in the missing numbers in the 1–100 number chart below.

1		3	4					9	10
	12	13	14		16	17			
21				25	26			29	30
31									
					46				50
			54					59	
						67		69	
71	72							79	80
	82								
91									100

18. Rewrite the following numbers in numerals.

twelve _____ fifty-four _____ seventeen _____

thirty _____ twenty-one _____ fourteen _____

19. Colour the **teen numbers**.

3 18 10 12

20. Fill in the blanks with the correct numbers.

a. The smallest teen number is _____.

b. The largest teen number is _____.

21.

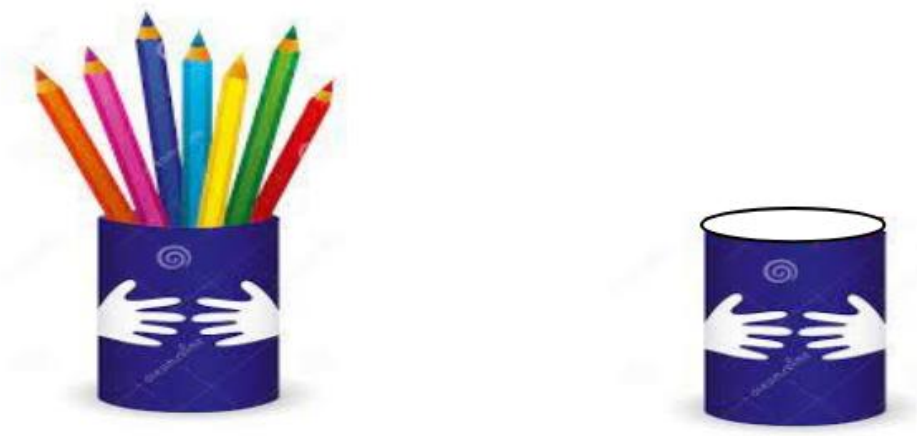

There are 1 7 pencils in cup A and cup B altogether.

Draw the number of pencils in cup B.

Cup A Cup B

22.

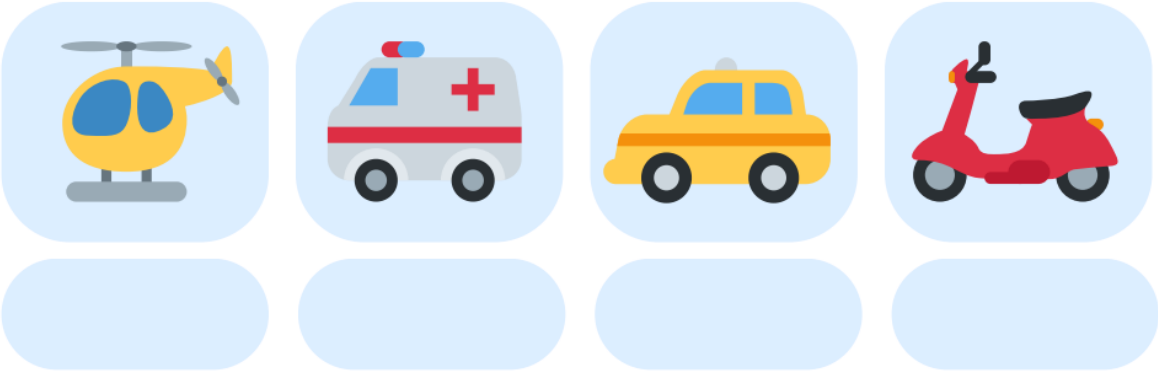

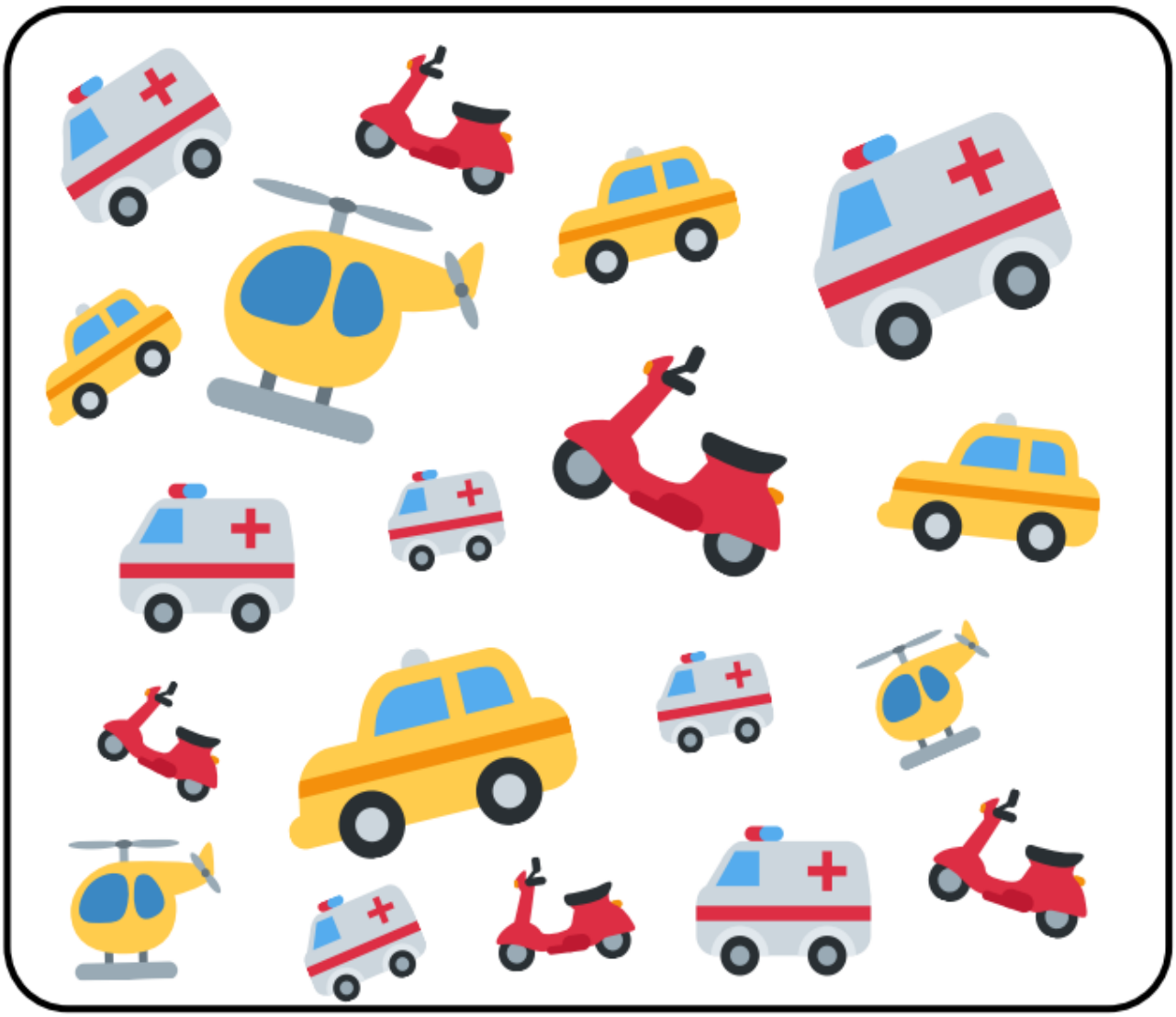

Count how many of each vehicle there are, then write the number in the box below the vehicle image.

23. Count and write the number.

a) 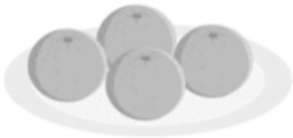

b) 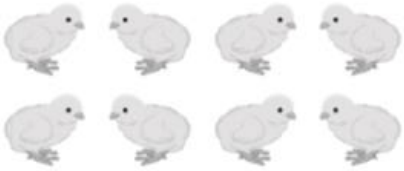

c) 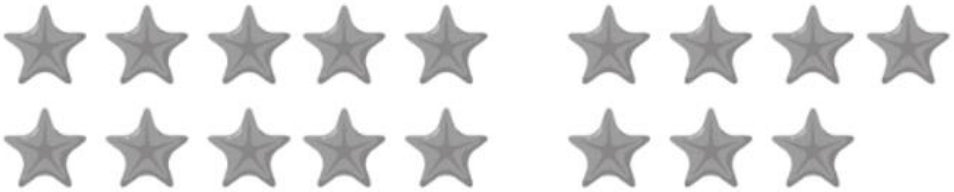

d) 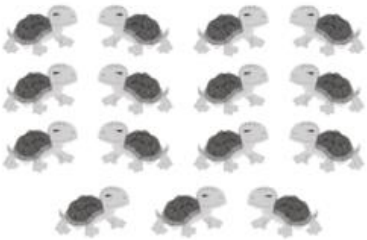

24. Count and write the number.

a) 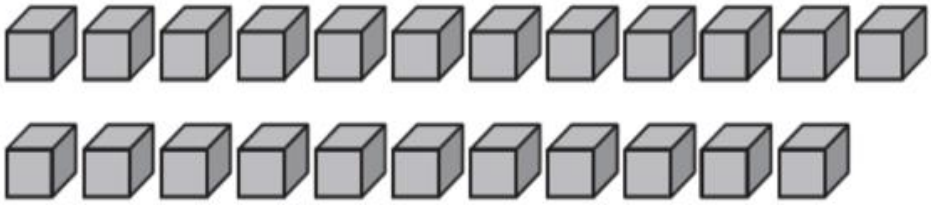

b) 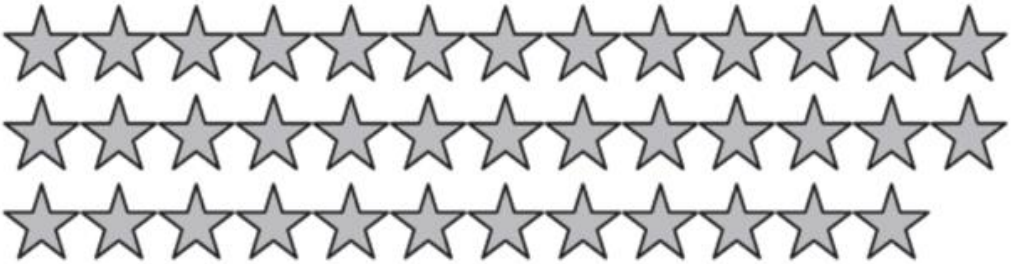

25.

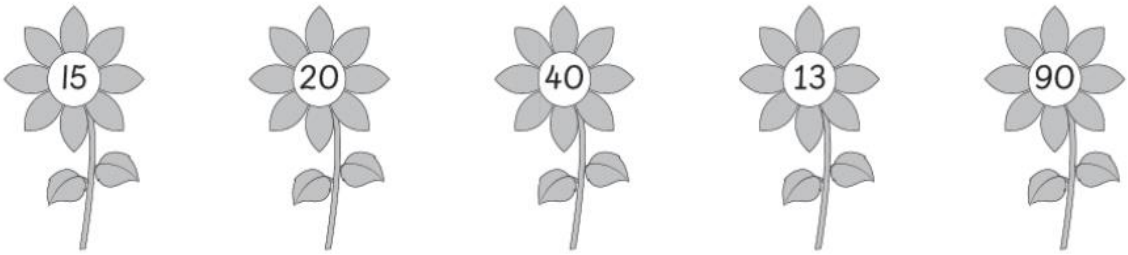

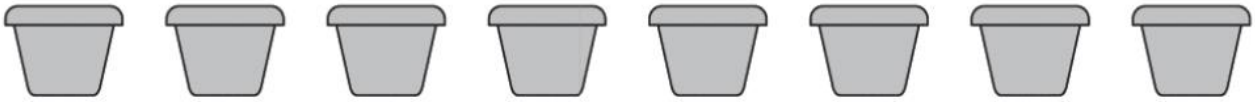

Join each flower to the correct pot.

thirteen ninety fifty fifteen fourteen forty twenty twelve

26.

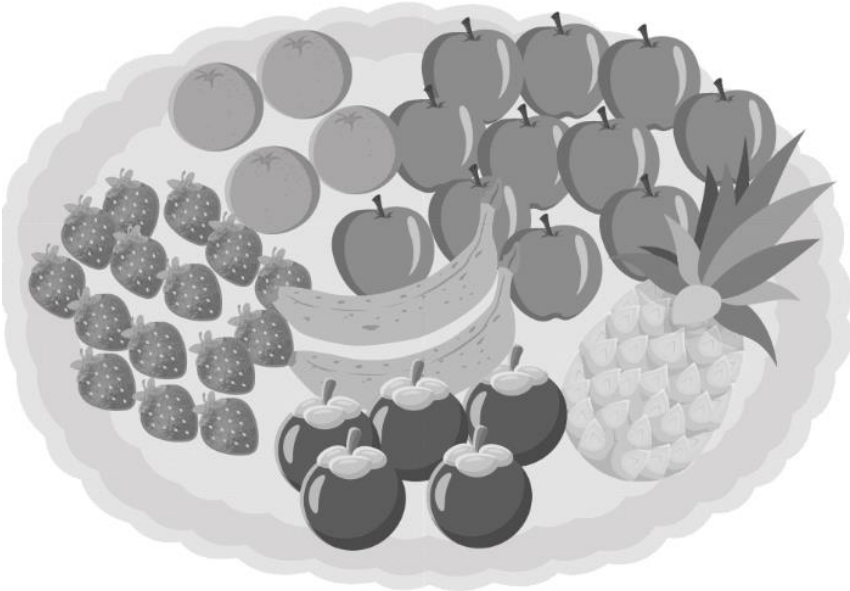

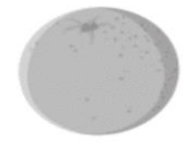

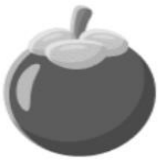

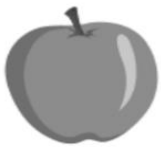

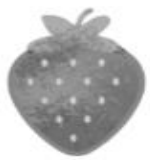

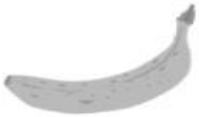

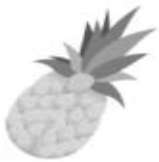

Count each type of fruit.

Write the number in numeral and in words.

27. Complete the table.

▯ stands for 10. □ stands for 1.

	Numeral	Word
a ▯▯▯▯▯▯▯□□□		
b	32	
c	50	

28. a)

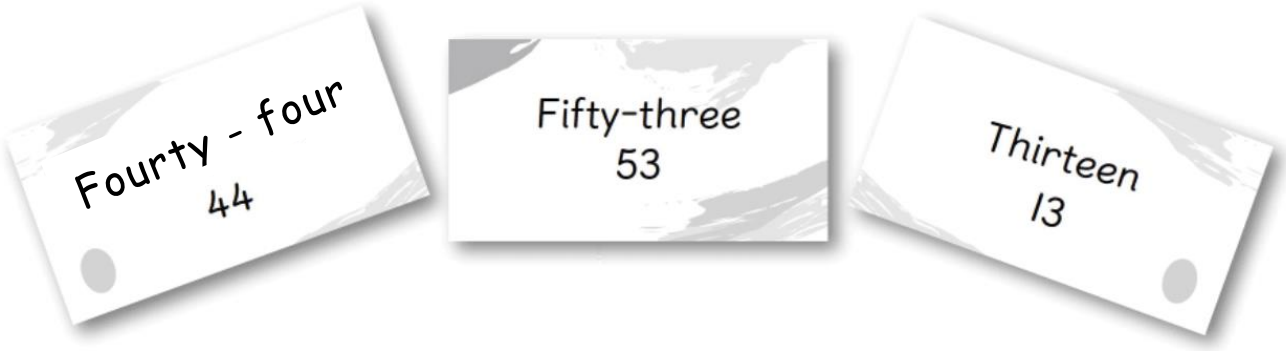

Circle the mistakes.

b) Write the correct words. _____